All About Number 7
Number Formation Activity

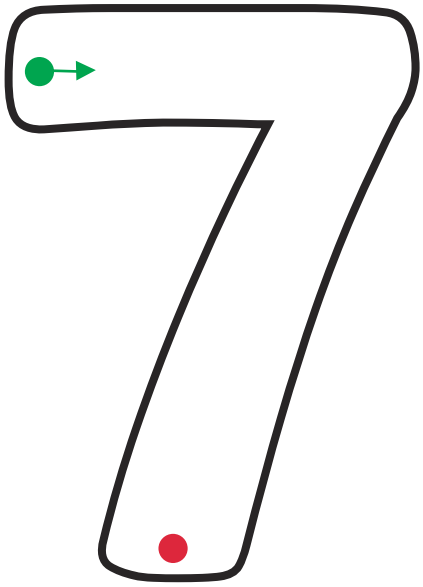

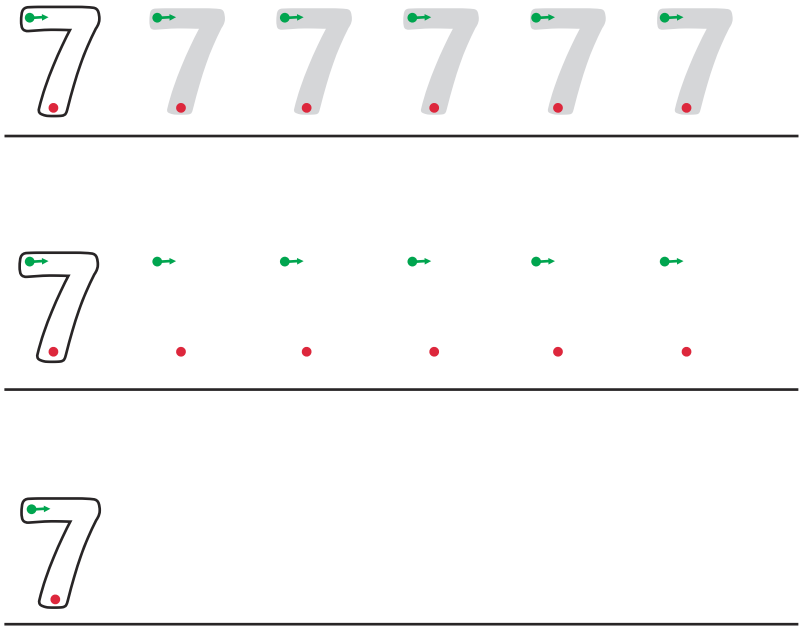

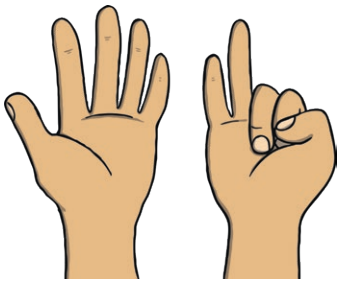

How many fingers are being shown?

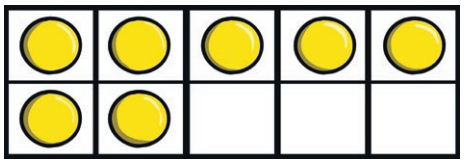

How many counters are in the ten-frame?

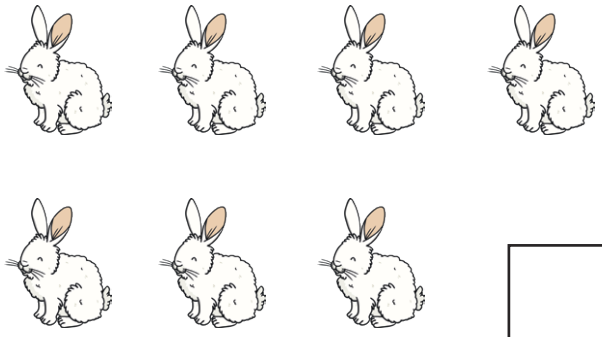

How many rabbits can you see?

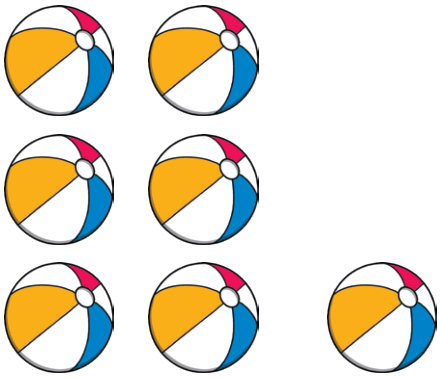

How many balls are there?